Tapices

01

Observa con atención cada uno de los tapices e identifica la opción que corresponde al espacio faltante.

ORIENTACIÓN ESPACIAL

1.

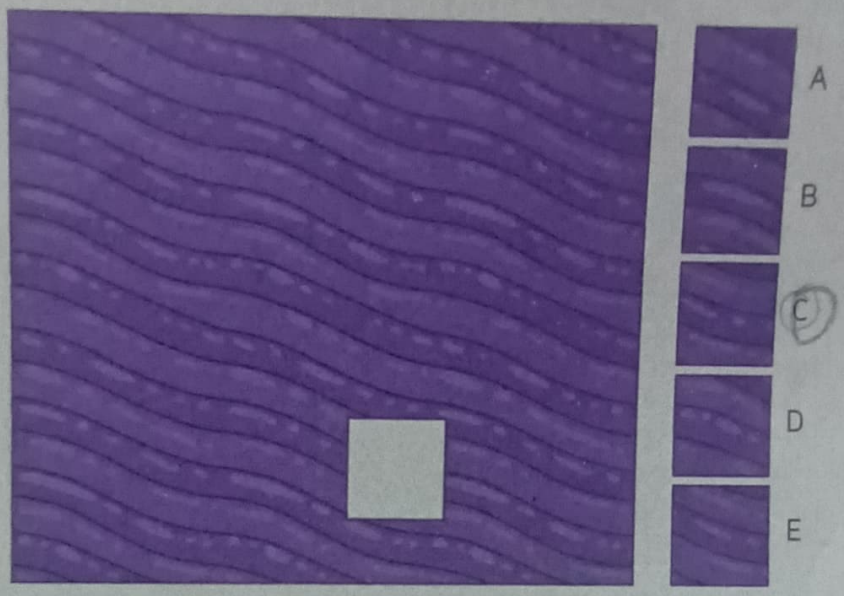

2.

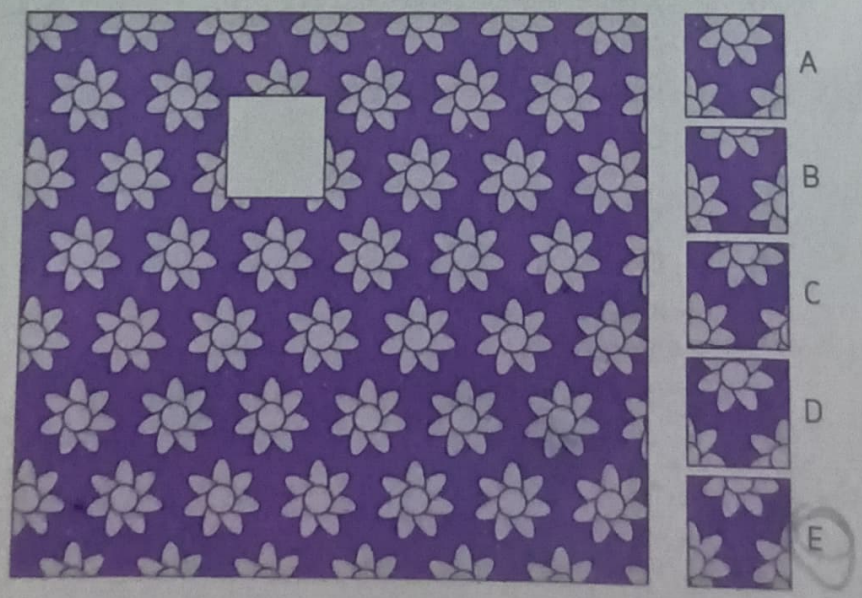

3.

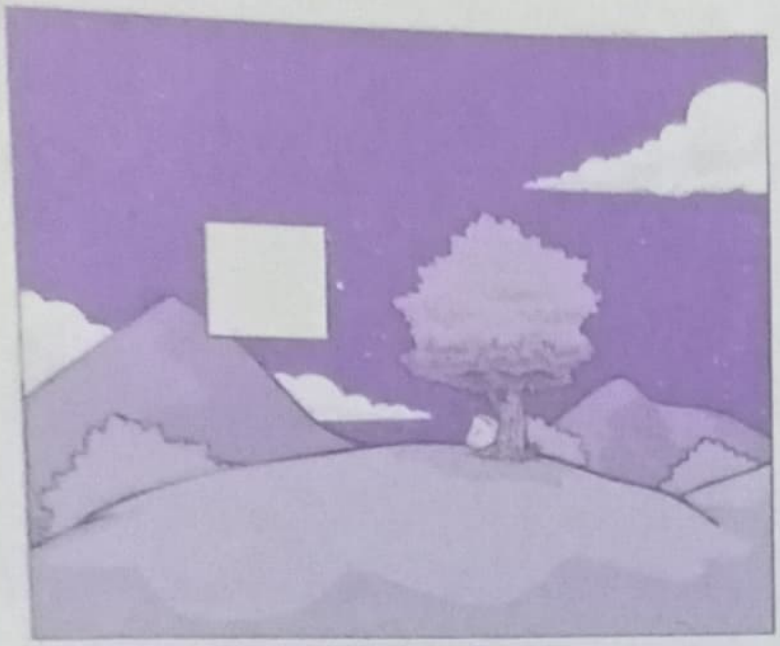

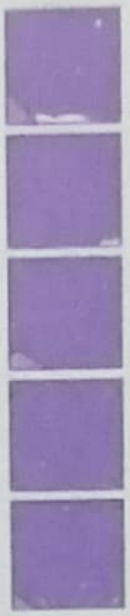

A

B

C

D

E

4.

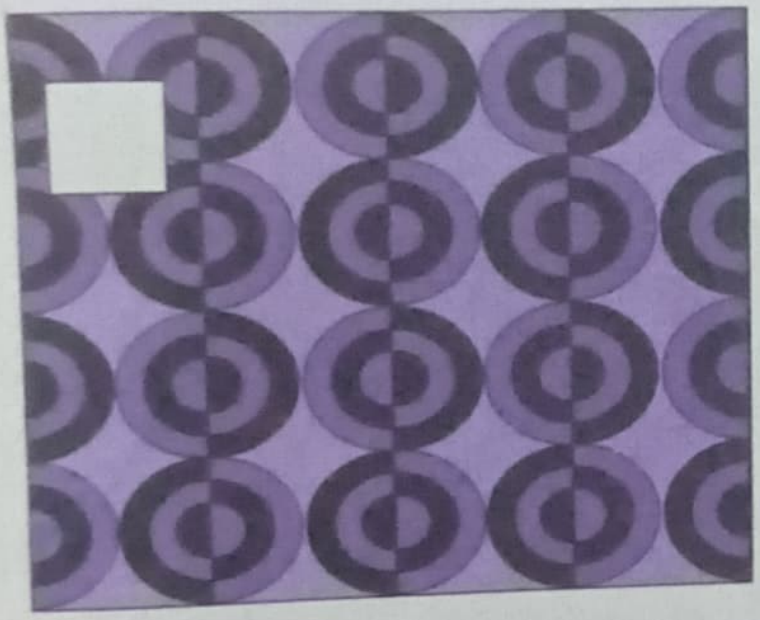

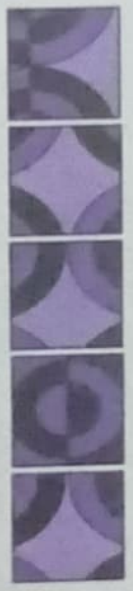

A

B

C

D

E

5.

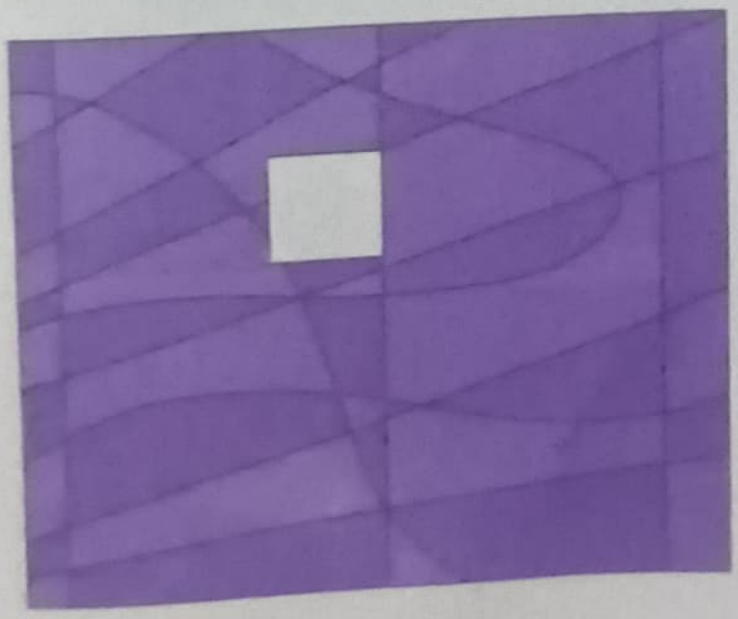

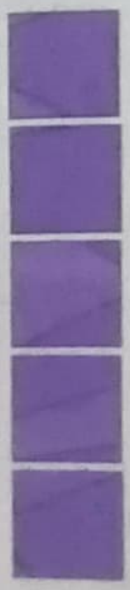

A

B

C

D

E

6.

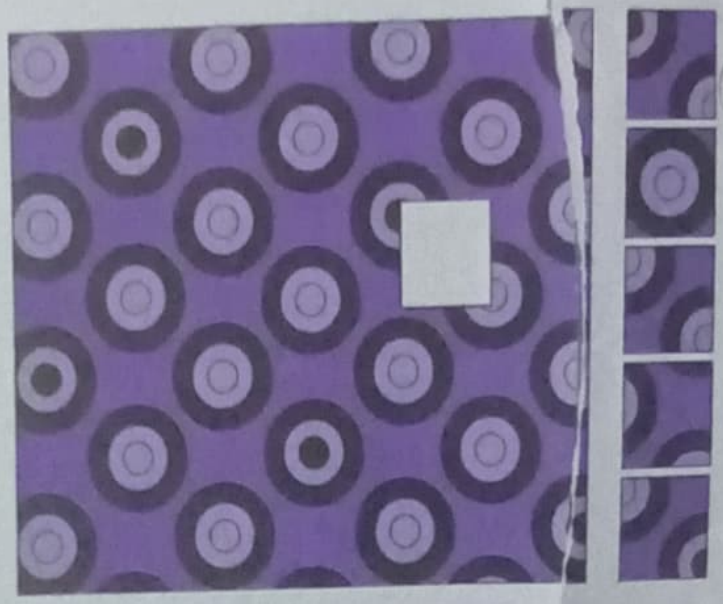

7.

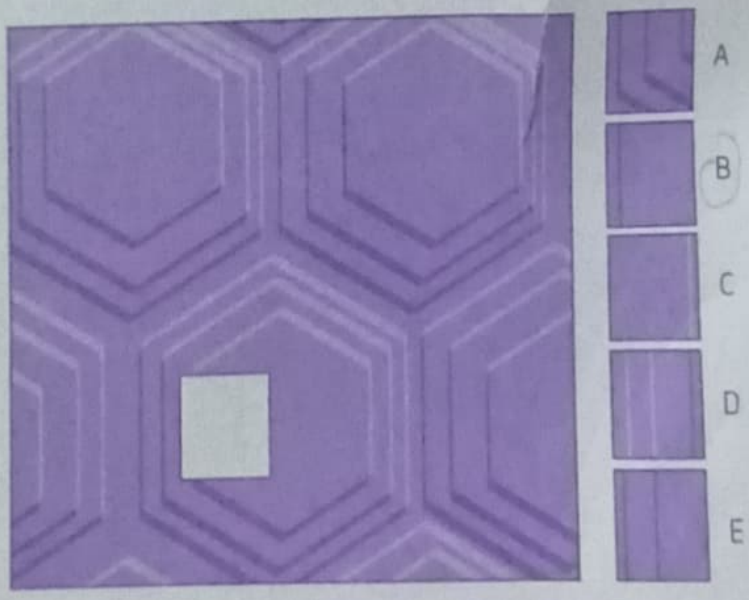

8.

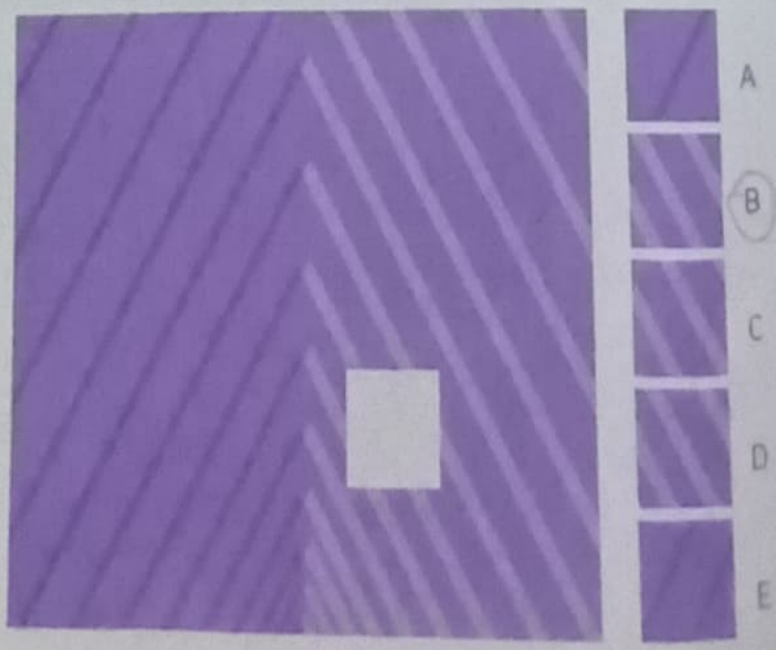

9.

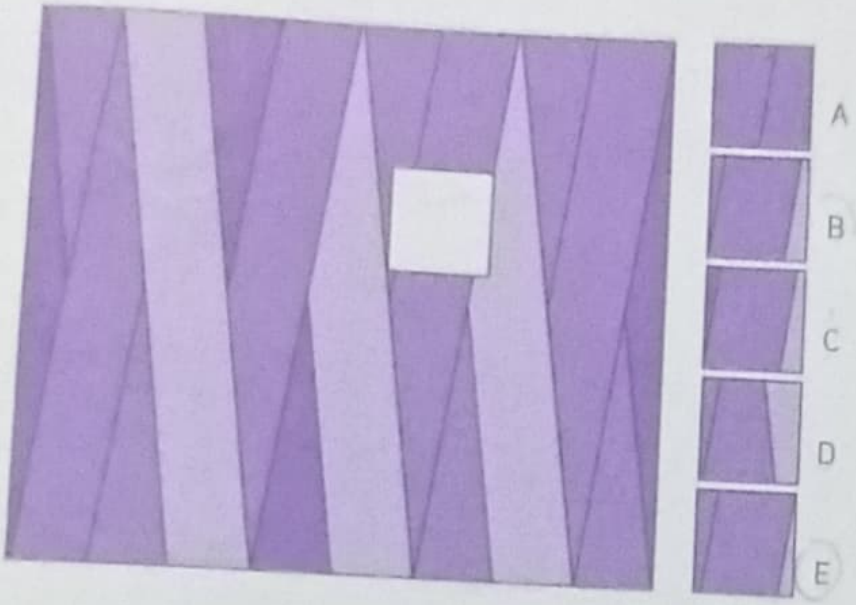

10.

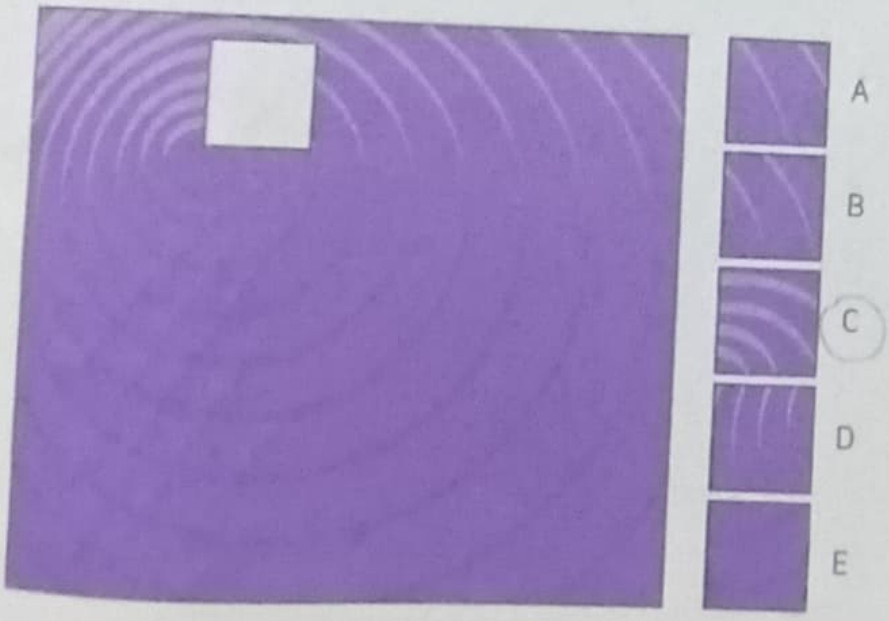

Reproduce cada uno de los tapices al doble de su tamaño. Ayúdate de la cuadrícula.

8.

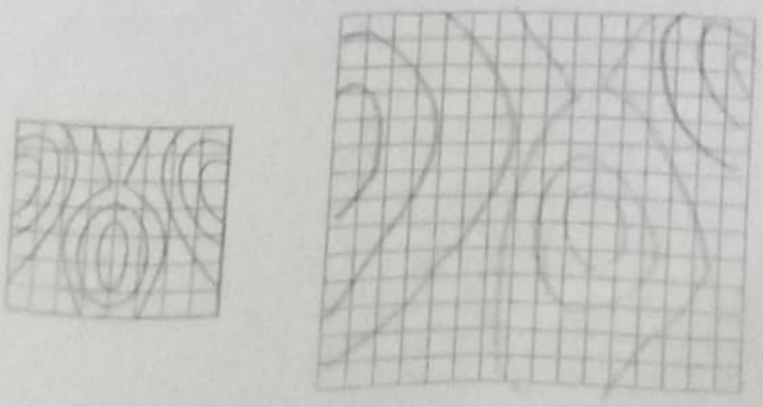

b.

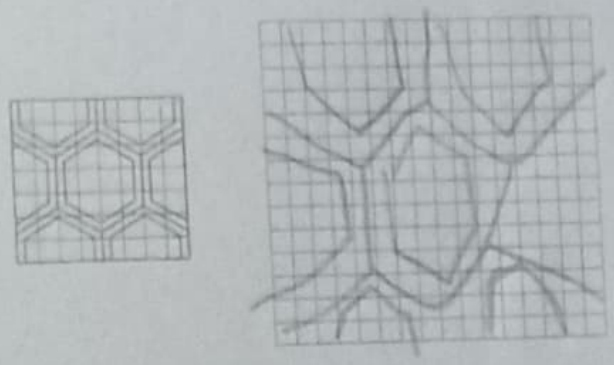

c.

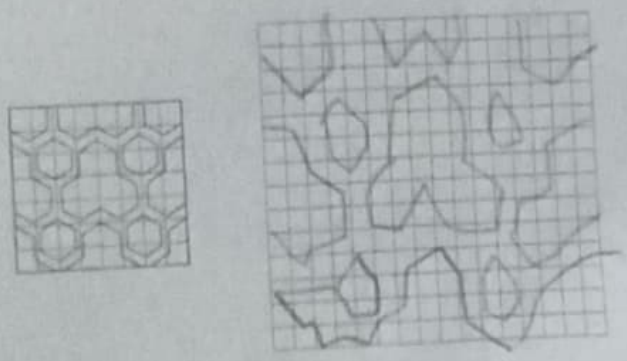

d.

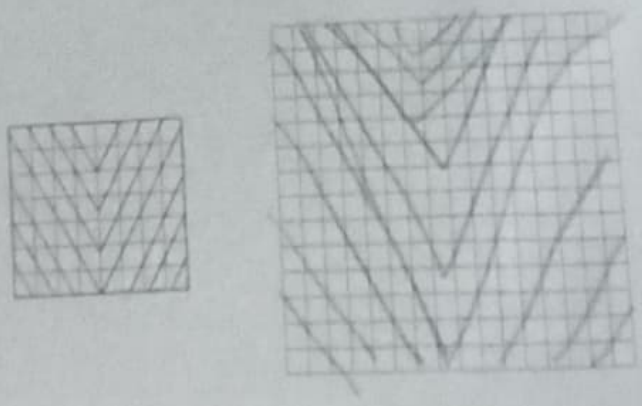

e.

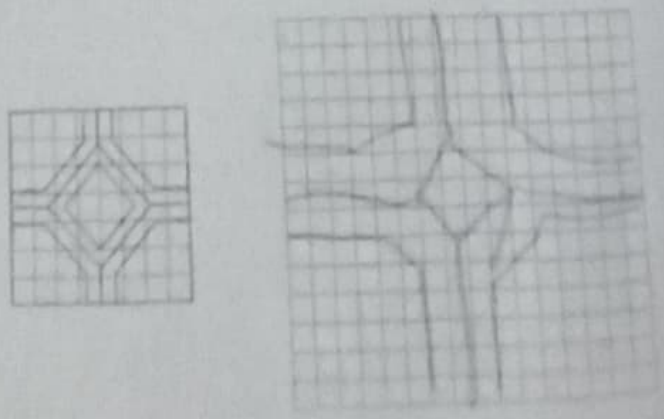